UNIVERSITY OF CAMBRIDGE INTERNATIONAL EXAMINATIONS
General Certificate of Education Ordinary Level

GEOGRAPHY **2217/01**

Paper 1 **October/November 2007**

INSERT

1 hour 45 minutes

READ THESE INSTRUCTIONS FIRST

This Insert contains Photographs A and B for Question 1, Figs 3A, 3B and 3C for Question 2 and Fig. 8 for Question 5.

This document consists of **6** printed pages and **2** blank pages.

SP (NF/KN) T45024
© UCLES 2007

UNIVERSITY *of* CAMBRIDGE
International Examinations

https://xtremepape.rs/

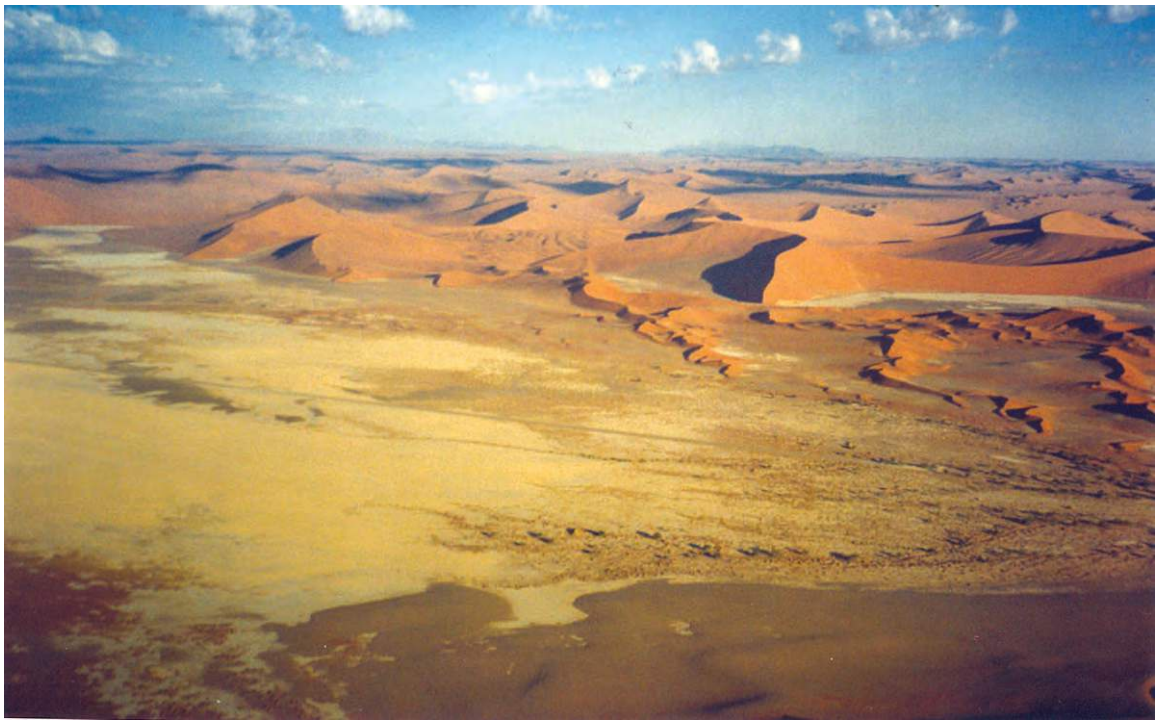

Photograph A for Question 1(b)

https://xtremepape.rs/

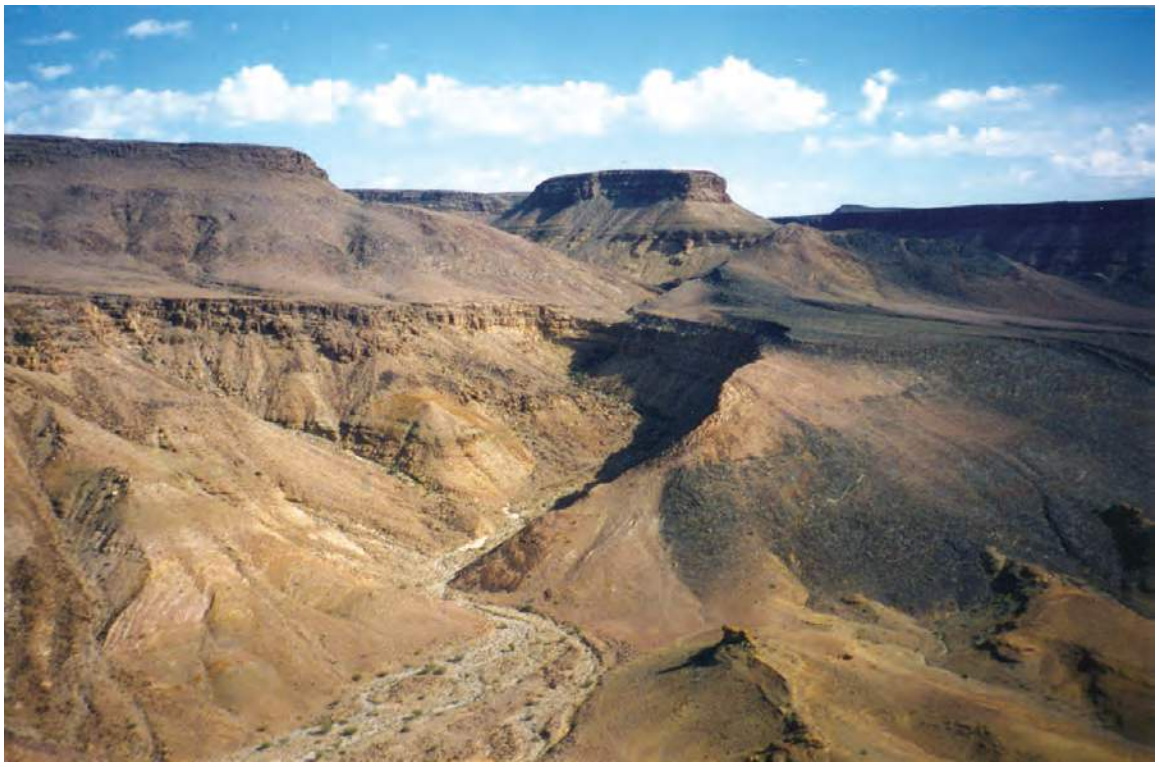

Photograph B for Question 1(b)

https://xtremepape.rs/

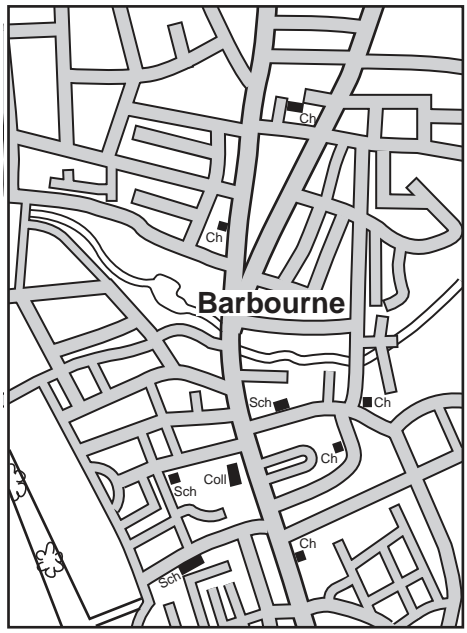

Barbourne

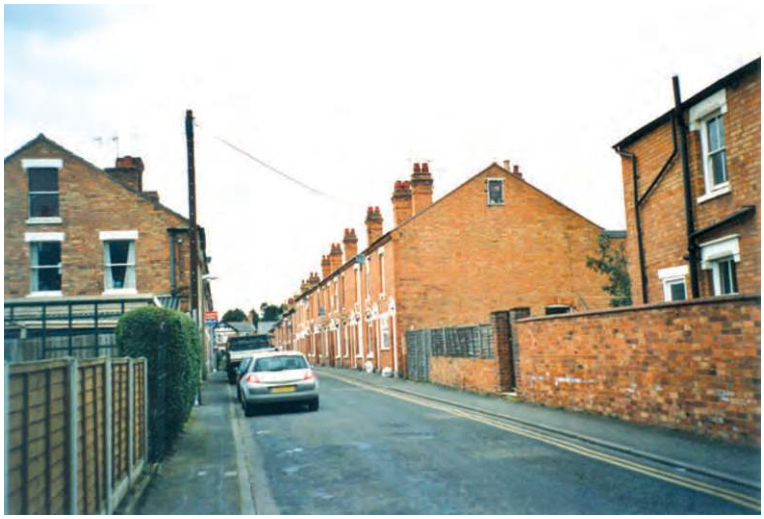

Key Ch Church
Coll College
Sch School

Fig. 3A for Question 2(b)

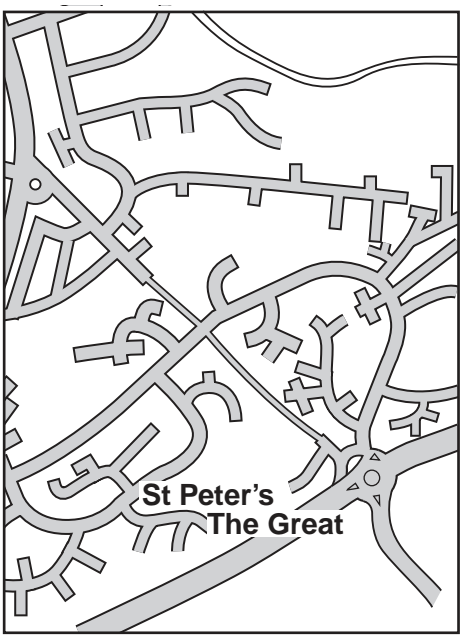

St Peter's

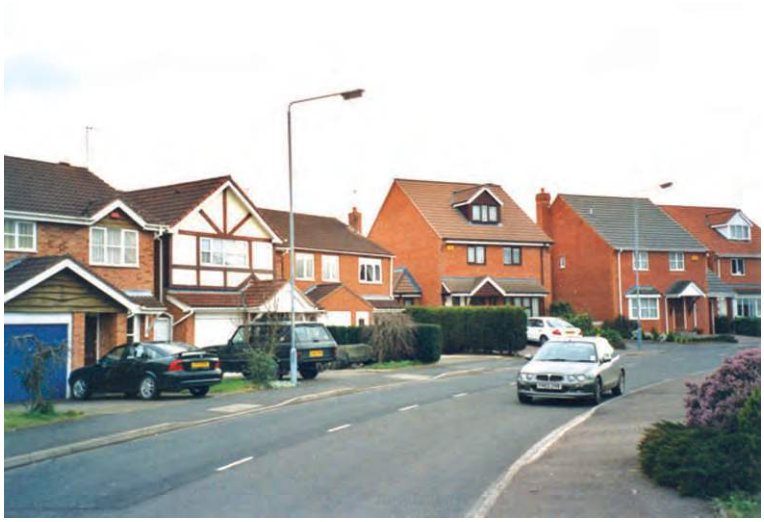

Fig. 3B for Question 2(b)

https://xtremepape.rs/

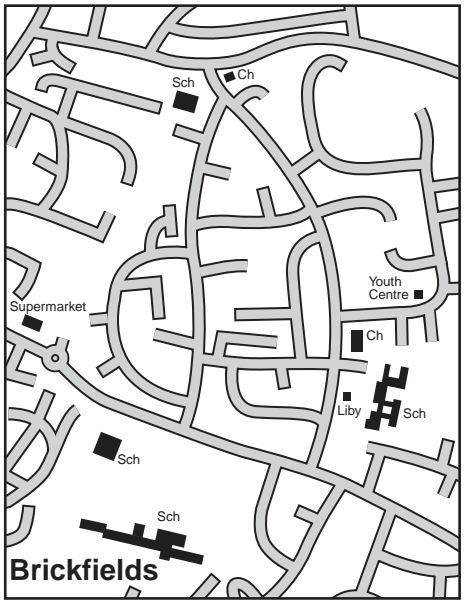

Brickfields

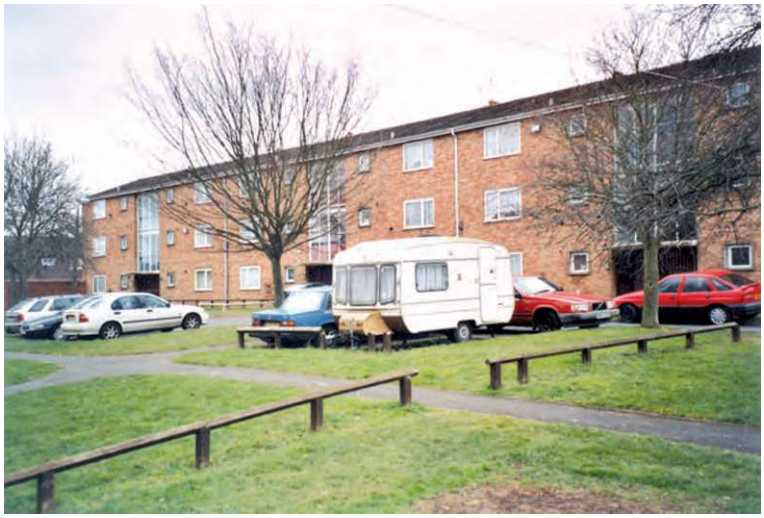

Key

	Ch	Church
	Liby	Library
	Sch	School

Fig. 3C for Question 2(b)

https://xtremepape.rs/

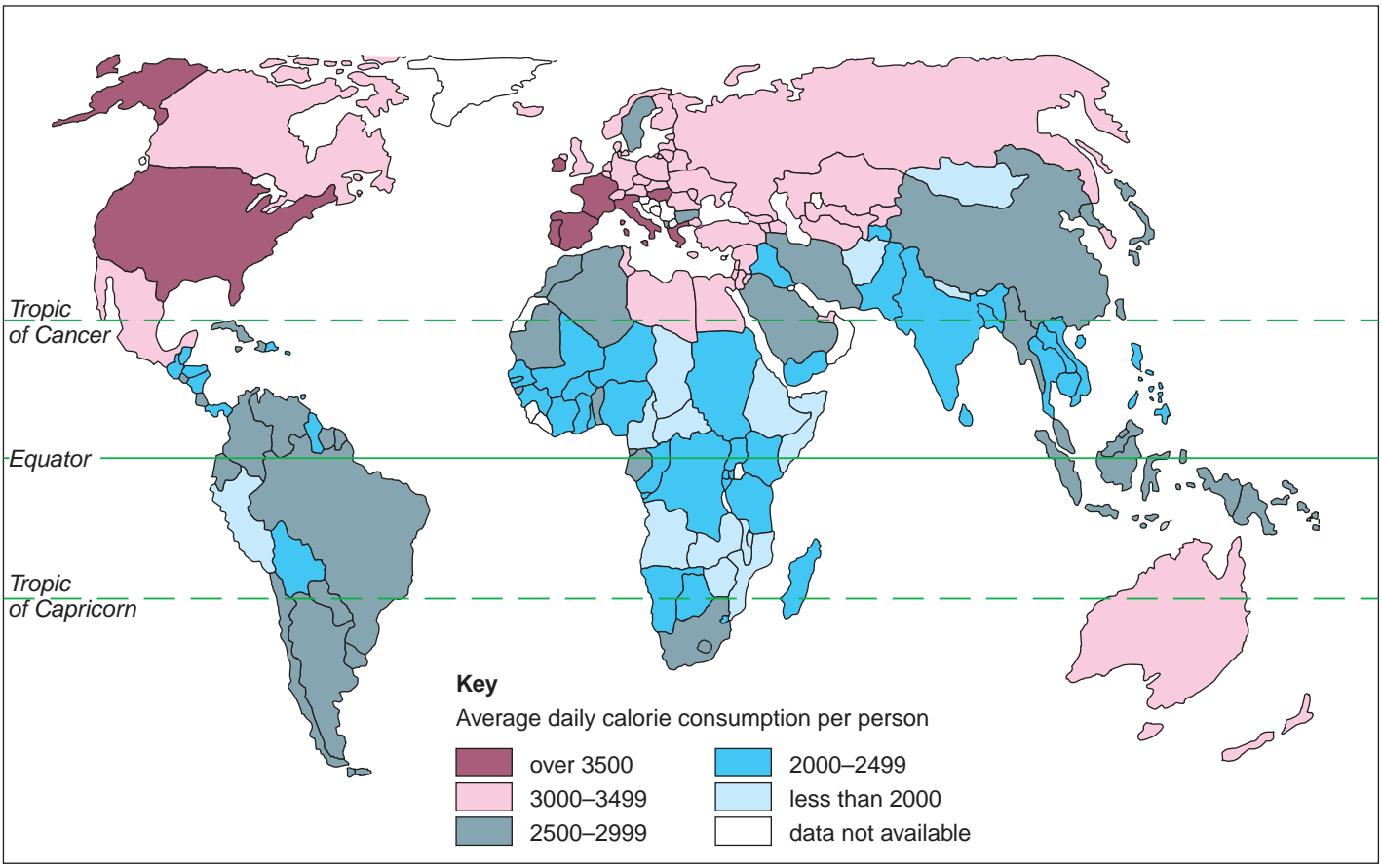

Fig. 8 for Question 5

https://xtremepape.rs/

BLANK PAGE

https://xtremepape.rs/

BLANK PAGE

University of Cambridge International Examinations is part of the Cambridge Assessment Group. Cambridge Assessment is the brand name of University of Cambridge Local Examinations Syndicate (UCLES), which is itself a department of the University of Cambridge.

https://xtremepape.rs/